SAYI ÖRÜNTÜLERİ

AŞAĞIDAKİ SAYI ÖRÜNTÜLERİNİ KURALINA GÖRE TAMAMLAYALIM

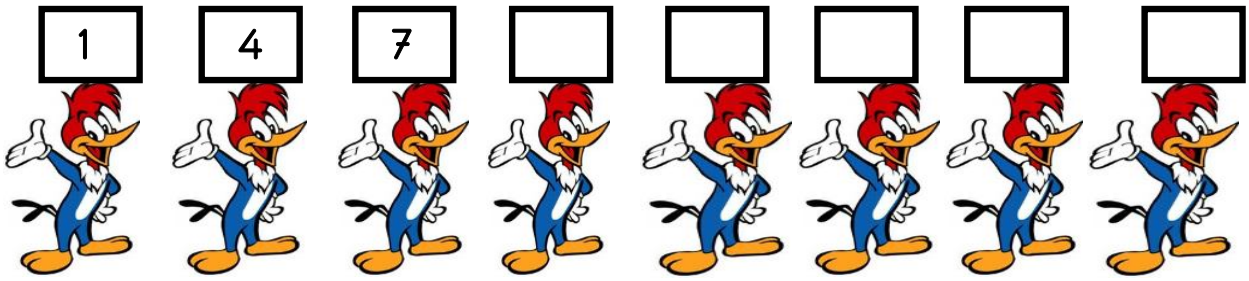

Kural:.....

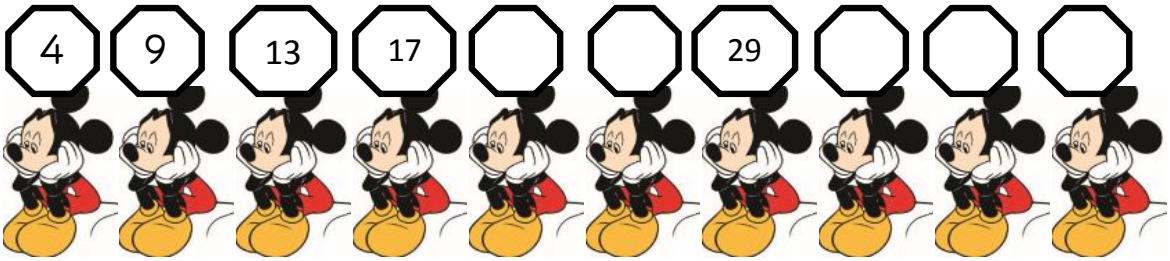

Kural:.....

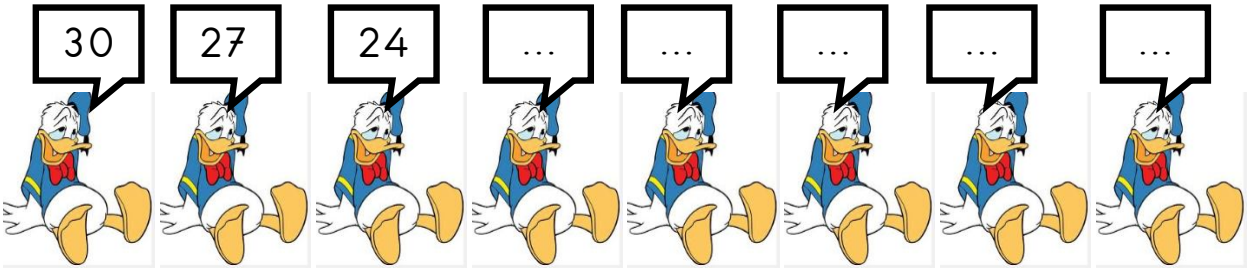

Kural:.....

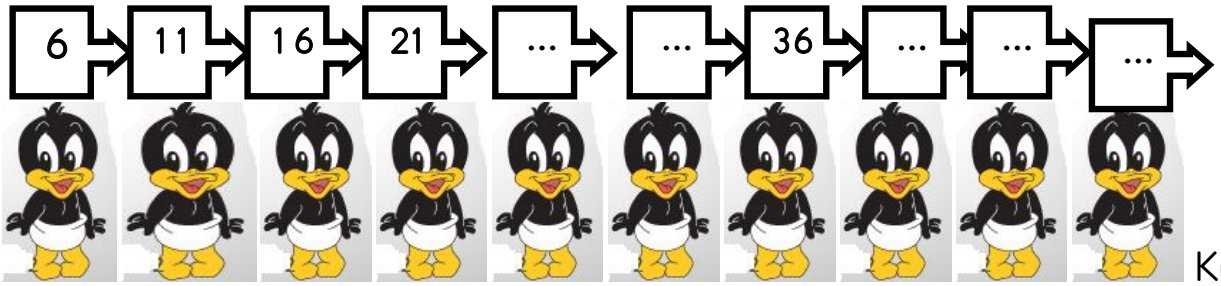

Kural:.....

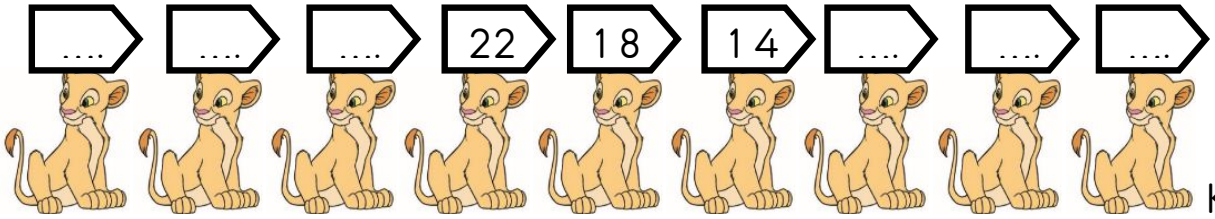

Kural:.....

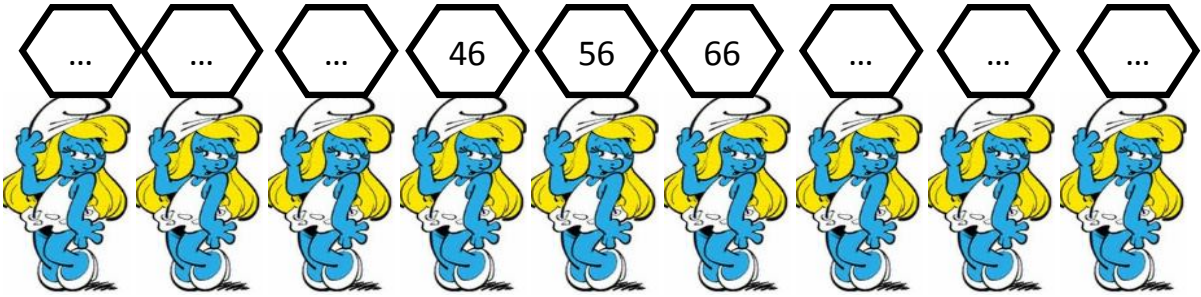

Kural:.....

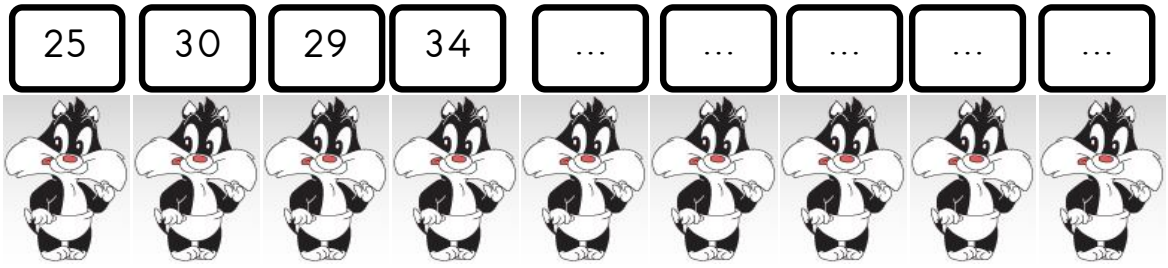

Kural:.....

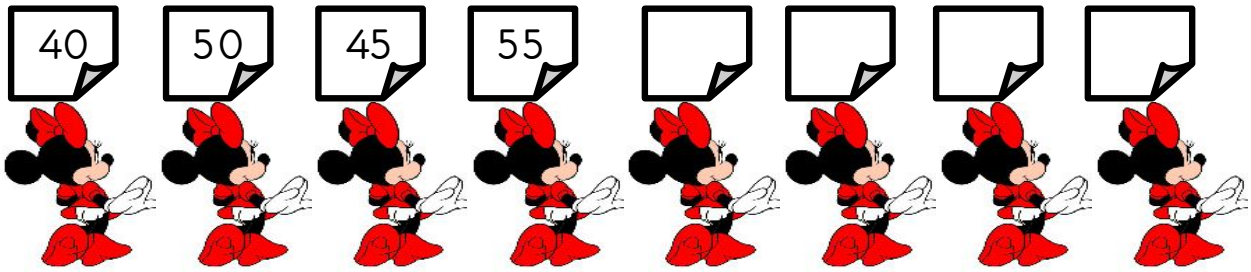

Kural:.....

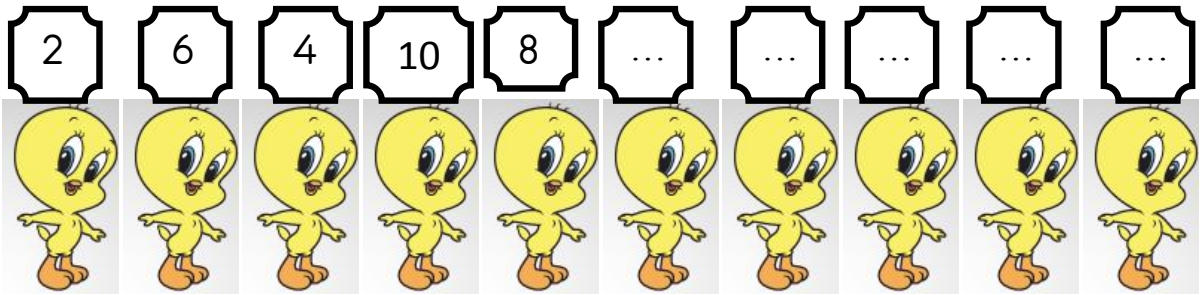

Kural:.....

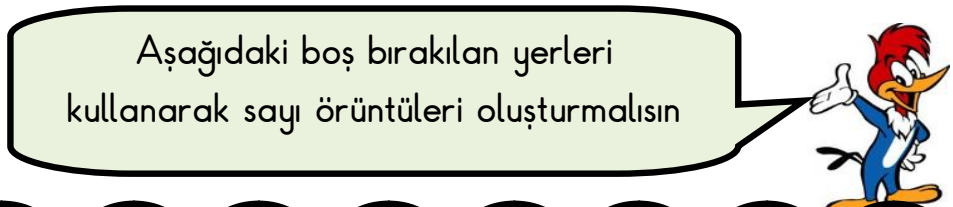

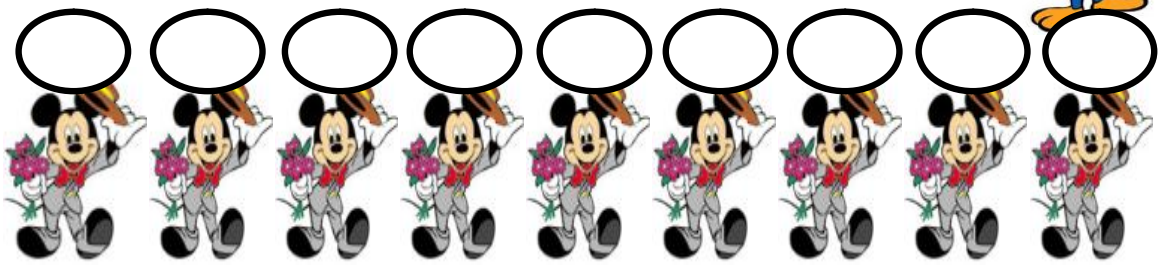

Kural:.....

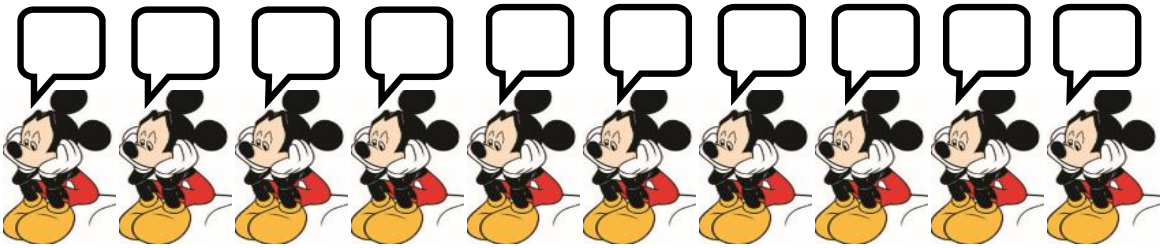

Kural:.....

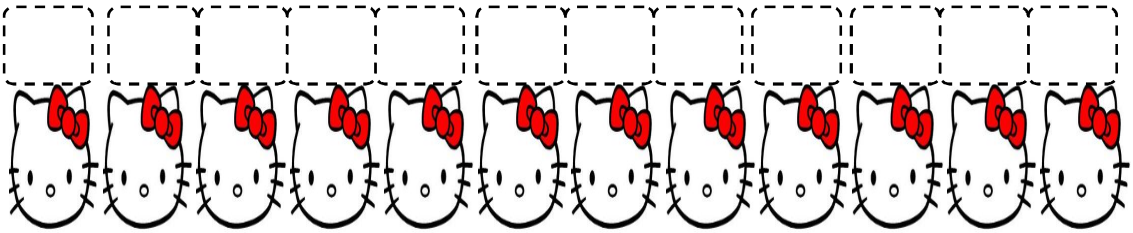